CATHEDRAL MATHS CHALLENGE

Autumn 2
Week 5

Put your entry in the CMC box by the end of school on:
Tuesday 11th December

Name: _____ Year: _____

EYFS (Nursery and Reception)

9 12 6 3

Write down what is two more or two less than the above numbers.

Challenge:

What is three more or three less than the above numbers?

KS1 (Year 1 & 2)

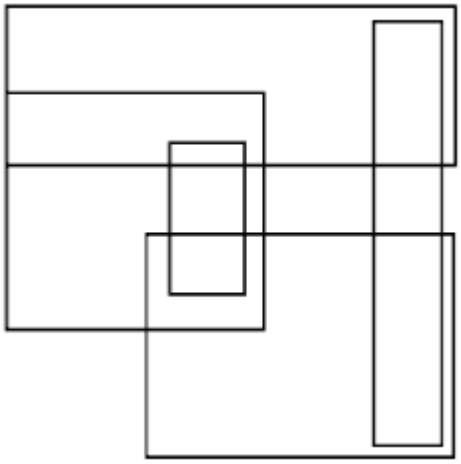

How many rectangles can you see?

LKS2 (Year 3 & 4)

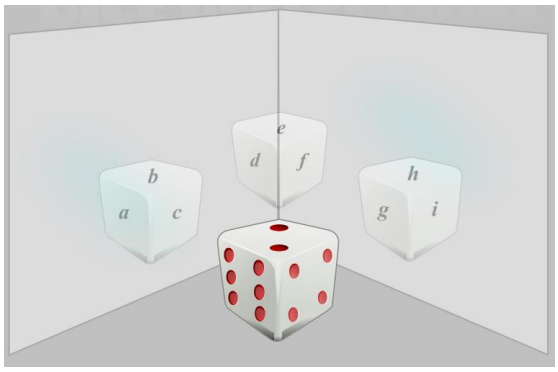

A dice is reflected in the mirror. What numbers would be on the reflected faces?

UKS2 (Year 5 & 6)

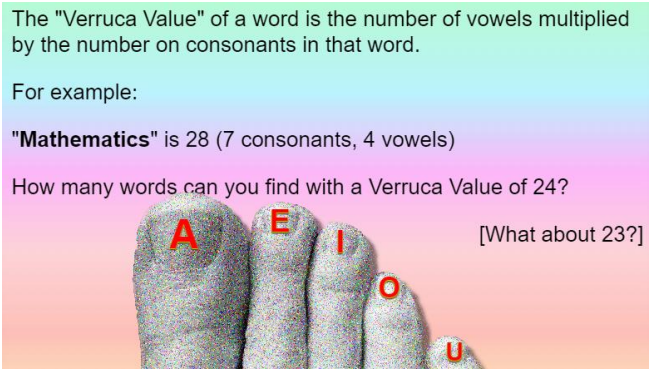

Extra: What is the Verruca Value of your name?

Remember you can work the challenge out any way you would like to: draw pictures, use materials like buttons as counters, count in your head… Just make sure you show this on your solution paper!

Working out space:

Now explain how you solved the problem!

Remember you can work the challenge out any way you would like to: draw pictures, use materials like buttons as counters, count in your head… Just make sure you show this on your solution paper!