Autumn 1
Half term

Please submit a picture of your work to:
mathschallenge@ictcathedral.org.uk

EYFS (Nursery and Reception)

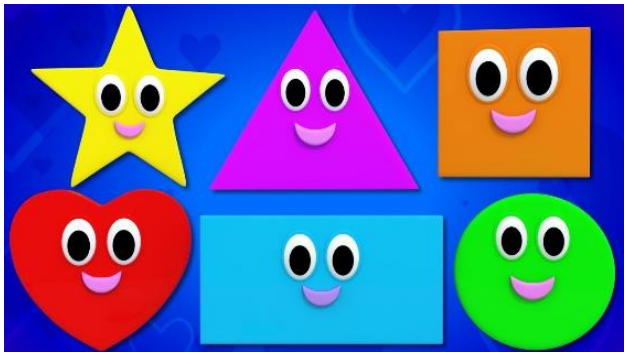

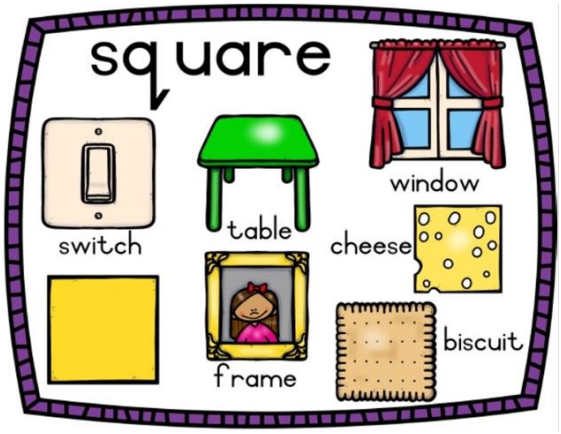

Go on a shape hunt in your house. What shapes can you find?
Draw the shapes on a piece of paper, and as an extra challenge, see if you can count the number of sides and corners that each shape has.

KS1 (Year 1 & 2)

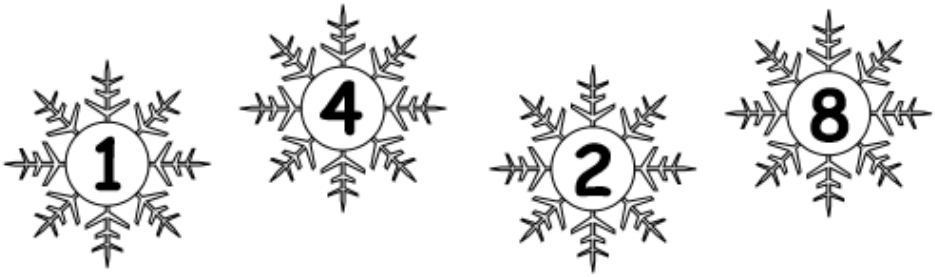

Choose from these numbers.

1. Pick a pair of numbers. Add them together. Write the numbers and the answer.
   Pick a different pair of numbers. Write the numbers and the answer.
   Keep doing it. How many different answers can you get?
2. Now take away one number from the other.
   How many different answers can you get now?

Remember you can work the challenge out any way you would like to: draw pictures, use materials like buttons as counters, count in your head.

KS2 (Year 3 & 4)

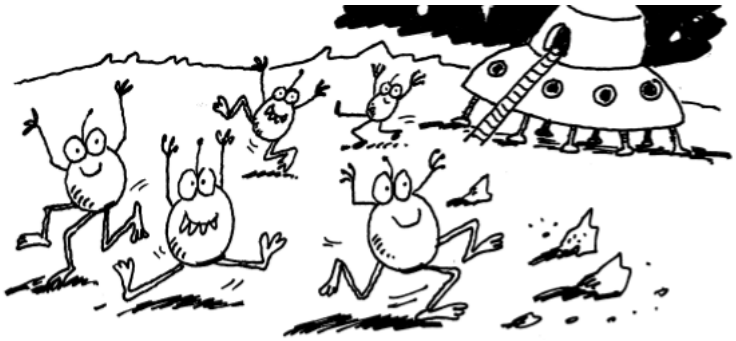

Some Tripods and Bipods flew from planet Zeno. There were at least two of each of them.
Tripods have 3 legs. Bipods have 2 legs. There were 23 legs altogether.
How many Tripods were there? How many Bipods?
Find two different answers.

KS2 (Year 5 & 6)

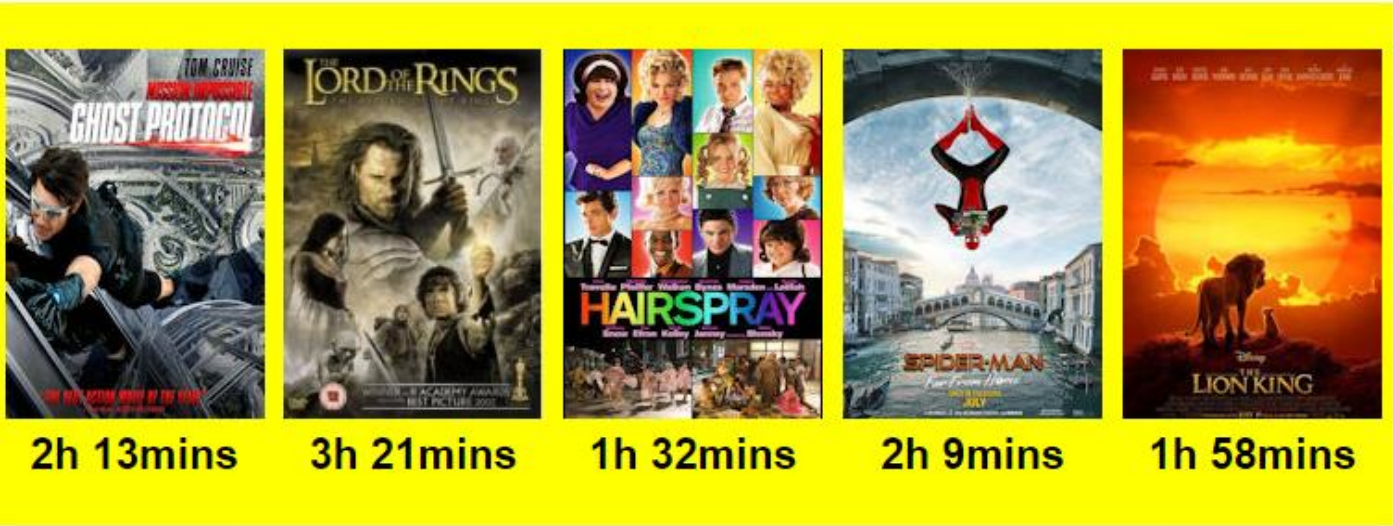

1. If you watched all of these films, one after the other, how long would it take? Give your answer in:
   a. minutes
   b. hours
2. If you started watching all the films at 9:15am, what time would you finish? (No breaks!)
3. Which three films have a total time of 5 hours and 39 minutes?

(Hint: A timeline can help with these questions)

Remember you can work the challenge out any way you would like to: draw pictures, use materials like buttons as counters, count in your head.